Problem Solving Strategies...

Look for a pattern.

□ ○ △ □ ○ △

Draw a picture

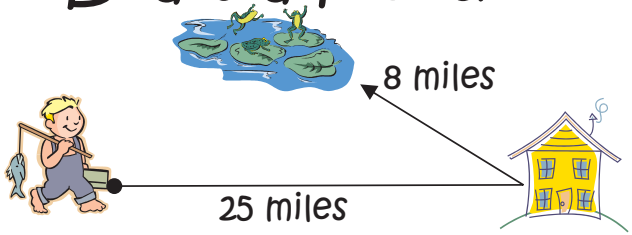

Act it out.

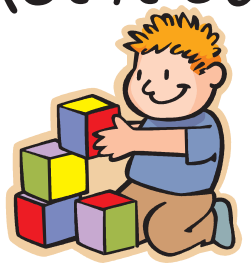

Guess and Check.

? ✓

Write a number sentence.

$5 \times 4 = 20$

Use logical reasoning.

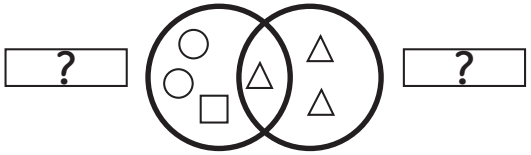

Work backwards.

? ← ×2 ← +2 ← 5

Make an organized list.

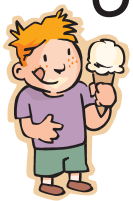

- Vanilla with chocolate
- Vanilla with rainbow
- Vanilla with raisins

Make a table.

# of people	1	2	3	4	5
# of eyes	2	4	6	8	10

Use a simpler problem.

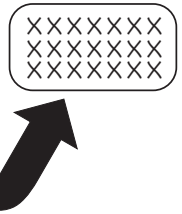

If I know 3×7=21
then I know 6×7 is
21 doubled =42

_____'s Strategy.

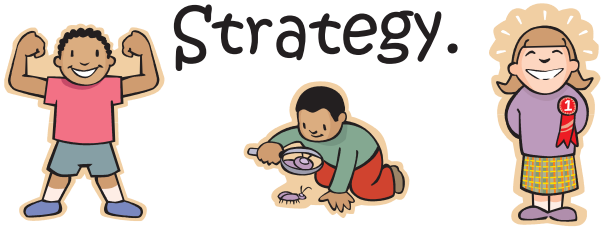

Problem Solving Strategies...

Look for a pattern.

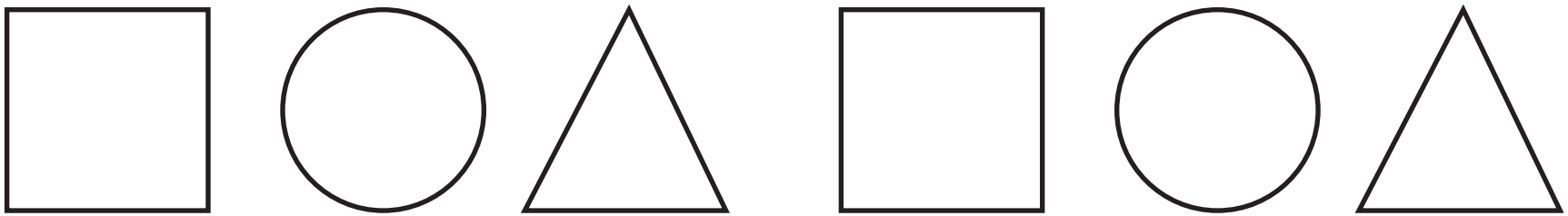

Draw a picture

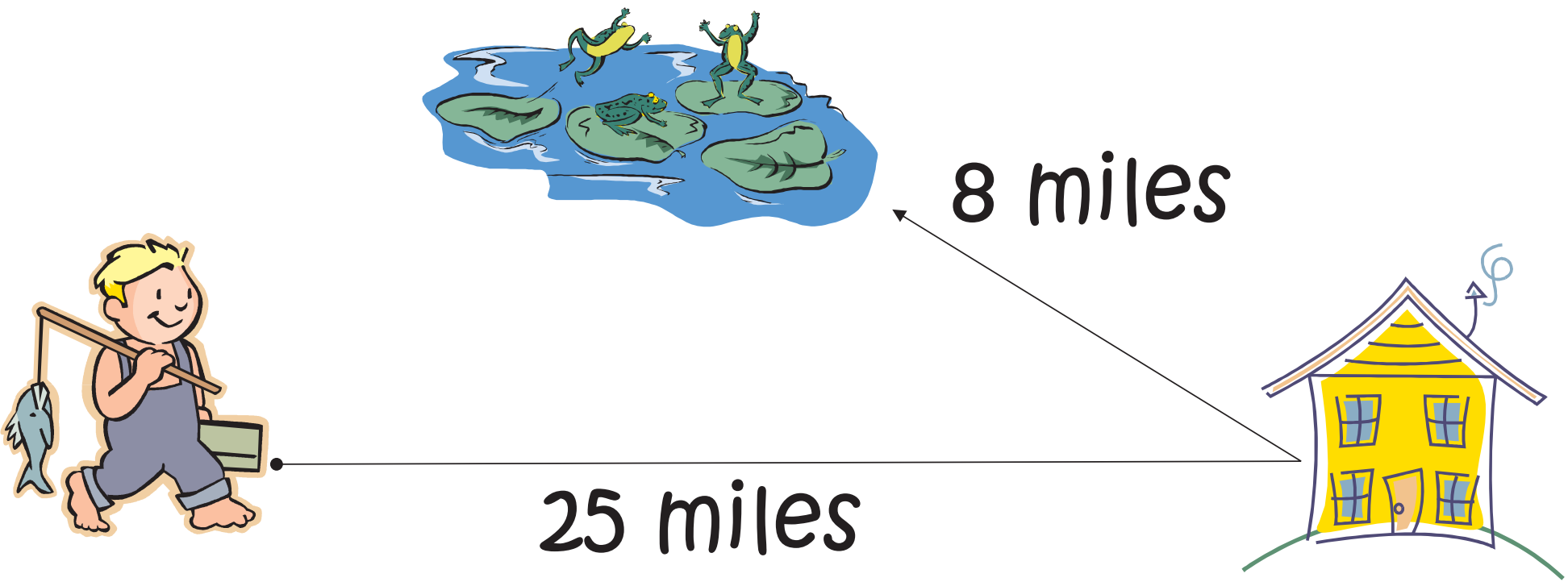

Act it out.

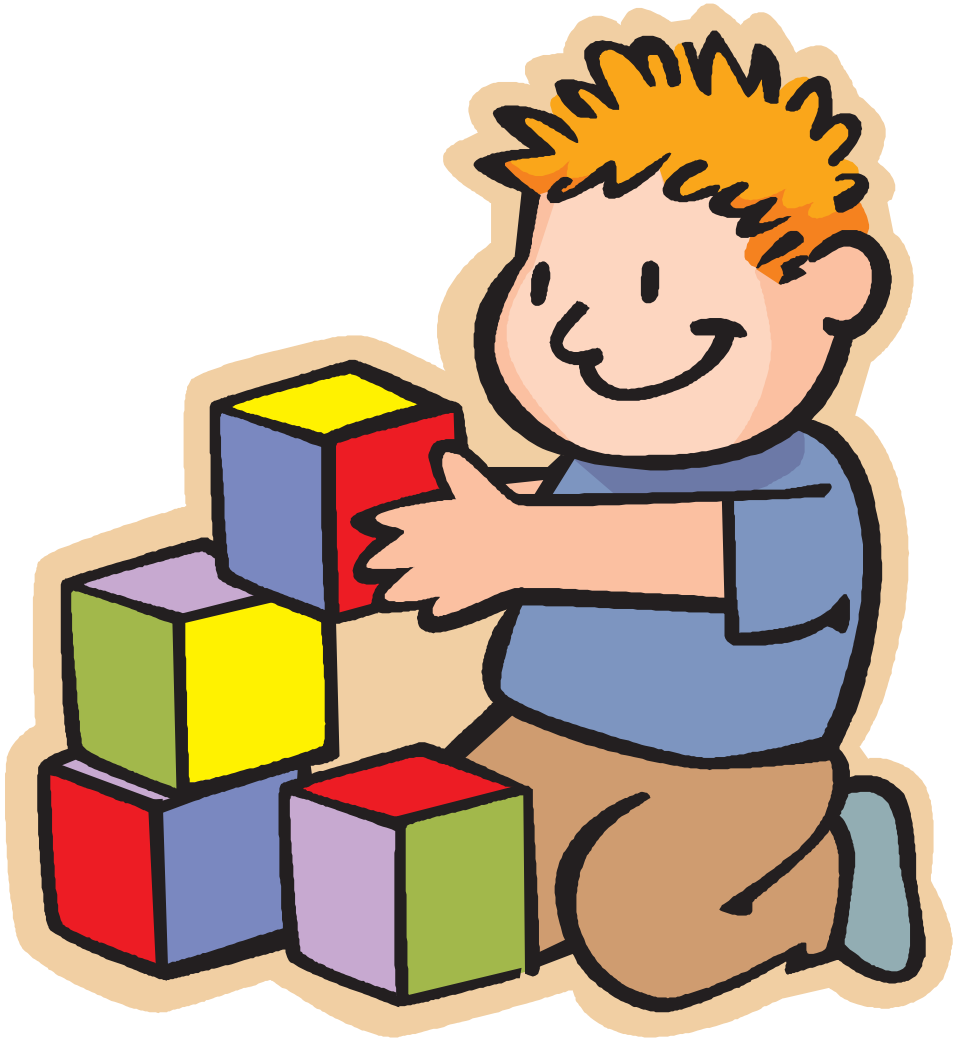

Guess and Check.

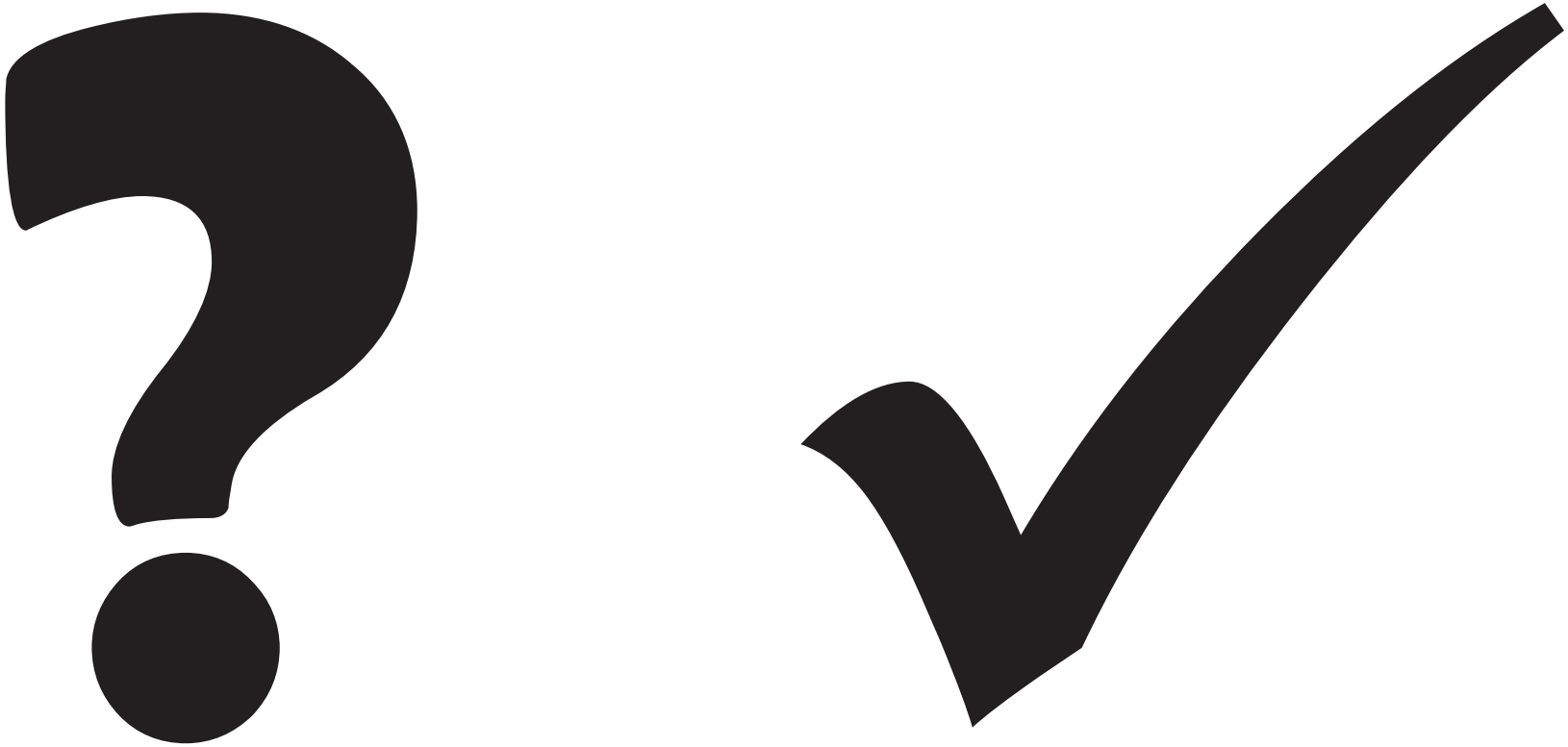

Write a number sentence.

$5 \times 4 = 20$

Use logical reasoning.

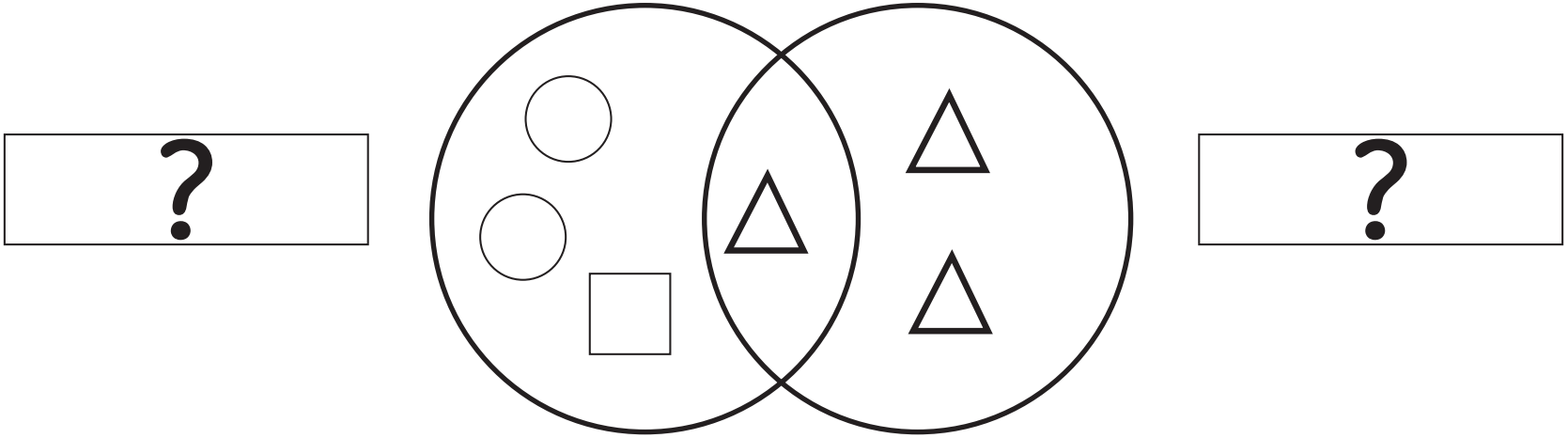

Work backwards.

? ← x2 ← +2 ← 5

Make an organized list.

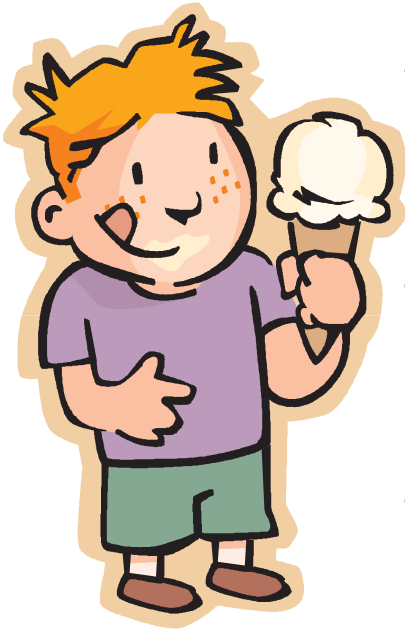

- vanilla with chocolate
- vanilla with rainbow
- vanilla with raisins

Make a table.

# of people	1	2	3	4	5
# of eyes	2	4	6	8	10

Use a simpler problem.

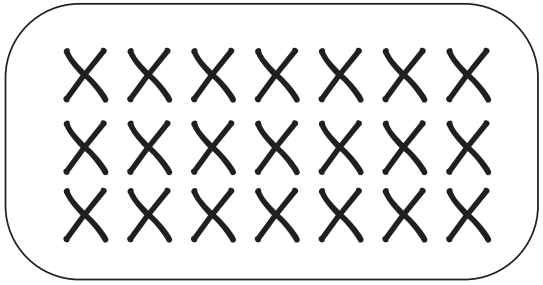

If I know 3×7=21
then I know 6×7 is
21 doubled =42

_____'s

Strategy.

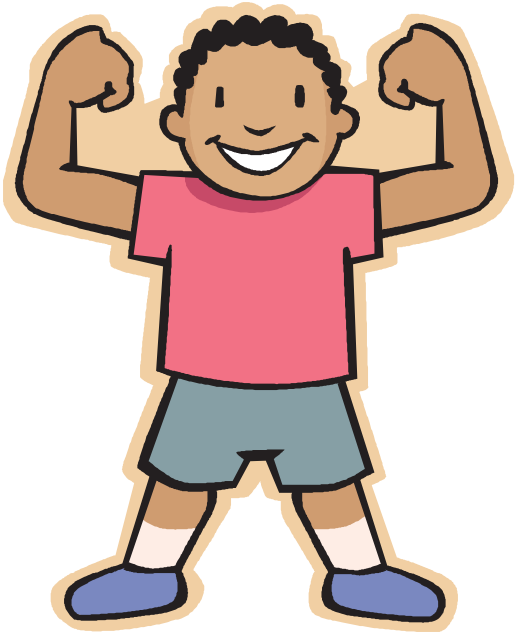

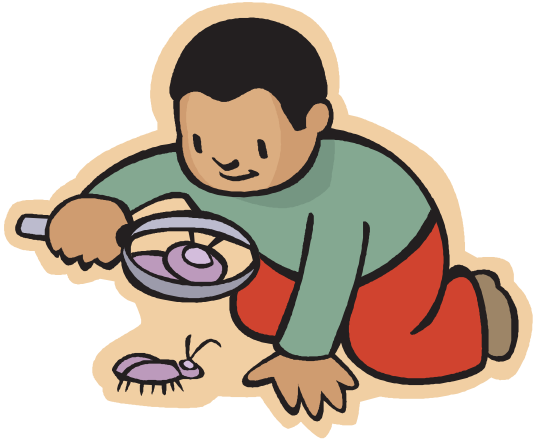

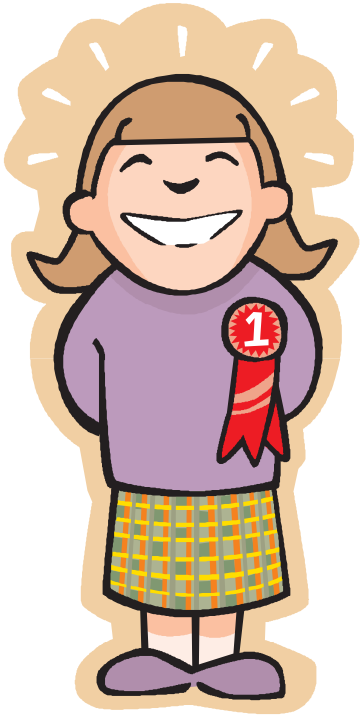